

$\square + \square = \square$


$\square + \square = \square$




$$\square + \square = \square$$



$$\square + \square = \square$$



□ + □ = □



□ + □ = □





$$\square + \square = \square$$



$$\square + \square = \square$$



$$\square + \square = \square$$




$$\square + \square = \square$$





—

=





—

=



— =




— =

4 - 3 =

10 - 4 =



$$\square - \square = \square$$



$$\square - \square = \square$$

7 leaves minus 5 leaves equals 2 leaves.

$$\square - \square = \square$$

5 walnuts minus 3 walnuts equals 2 walnuts.

$$\square - \square = \square$$